Скільки яблук?

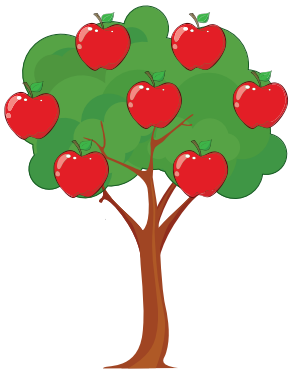

7

5 2

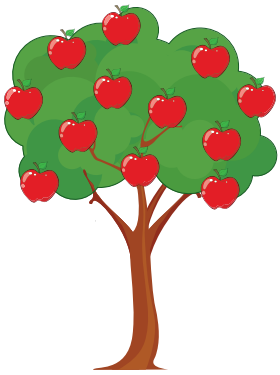

10

12 15

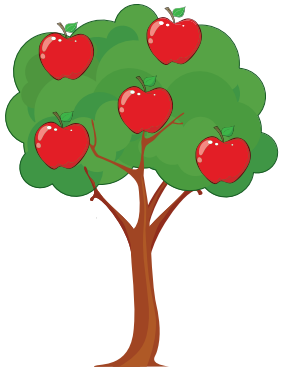

3

7 5

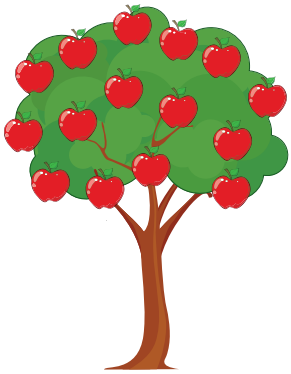

15

10 5

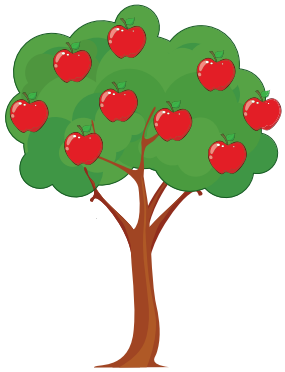

9

8 11

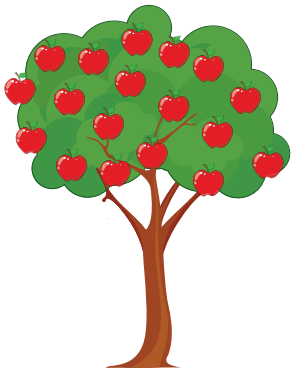

15

12 18

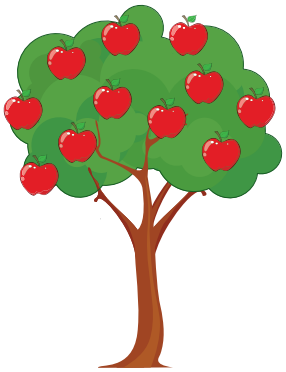

11

10 12

© hand2mind, Inc.